Խնդիրներ լուցկու հատիկներով

Տեղաշարժելով 1 լուցկու հատիկ, ստացիր ճիշտ հավասարություն:

1.

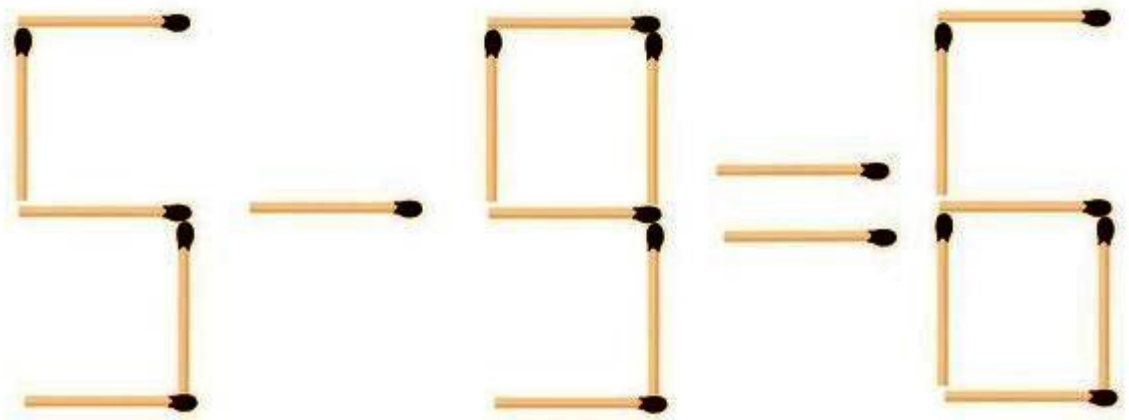

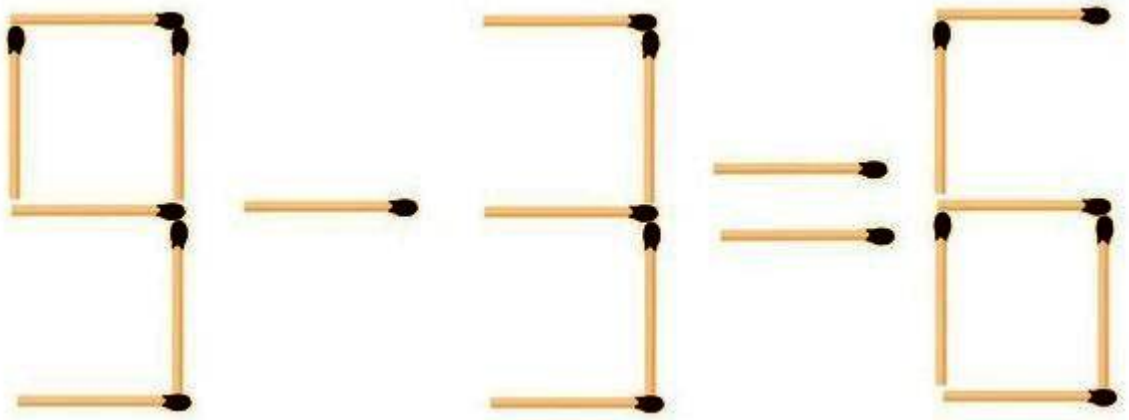

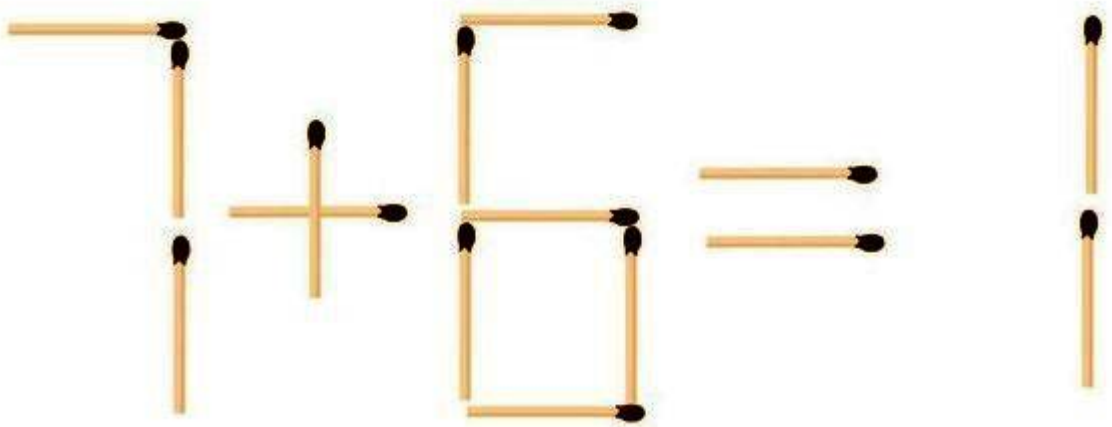

2.

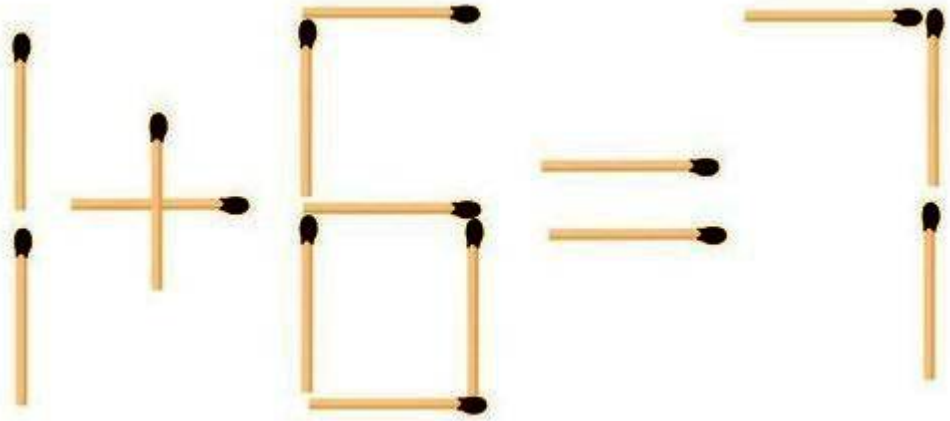

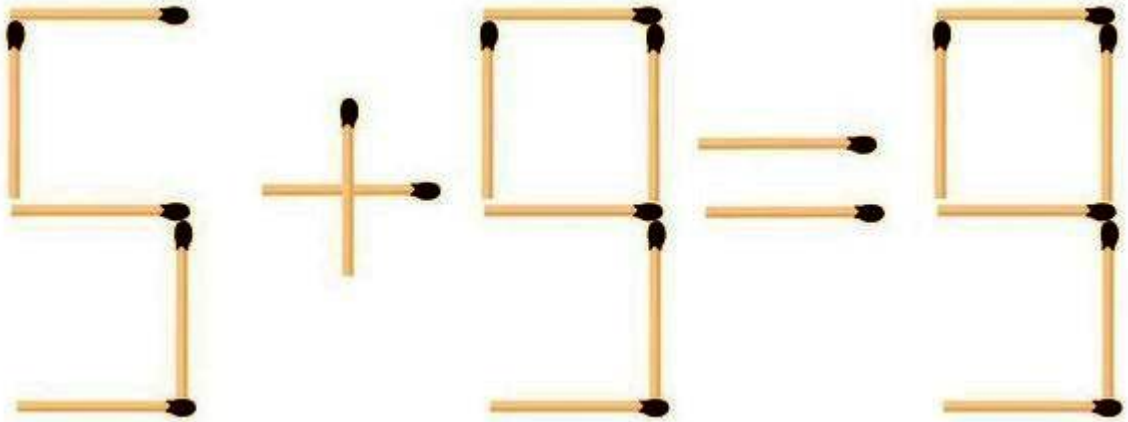

3.

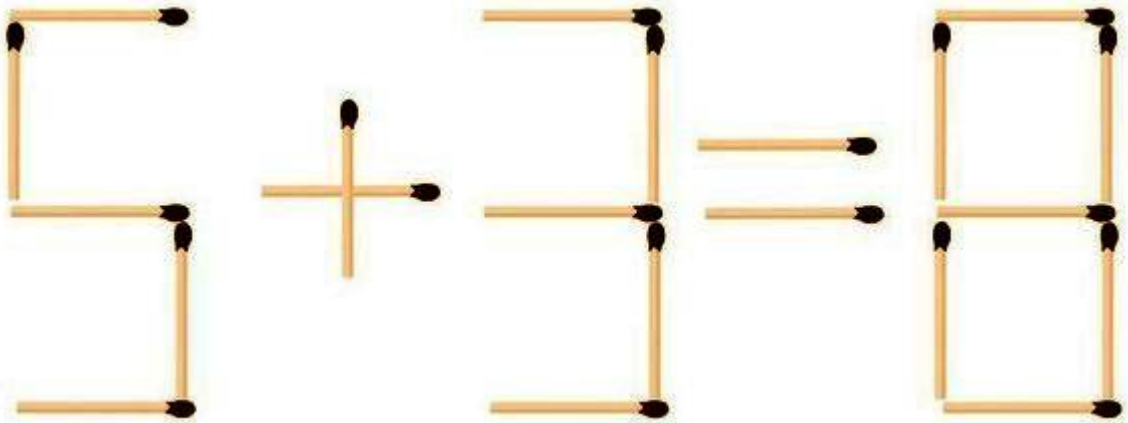

4.

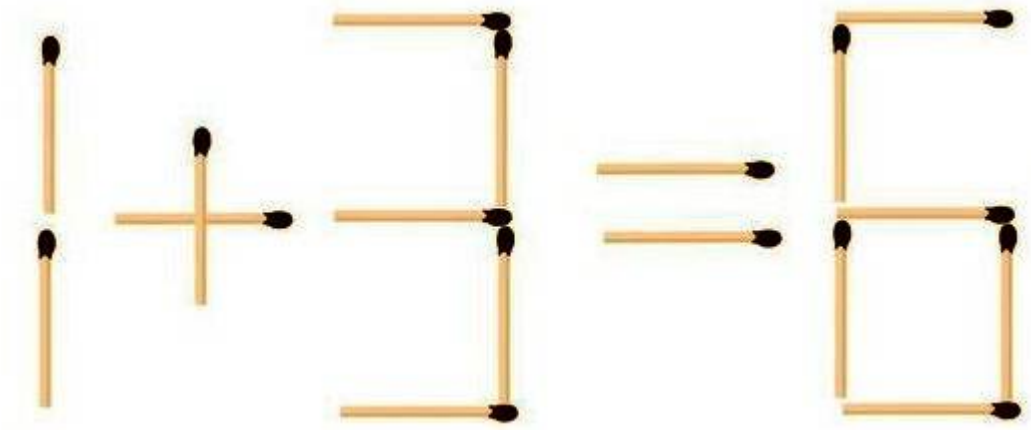

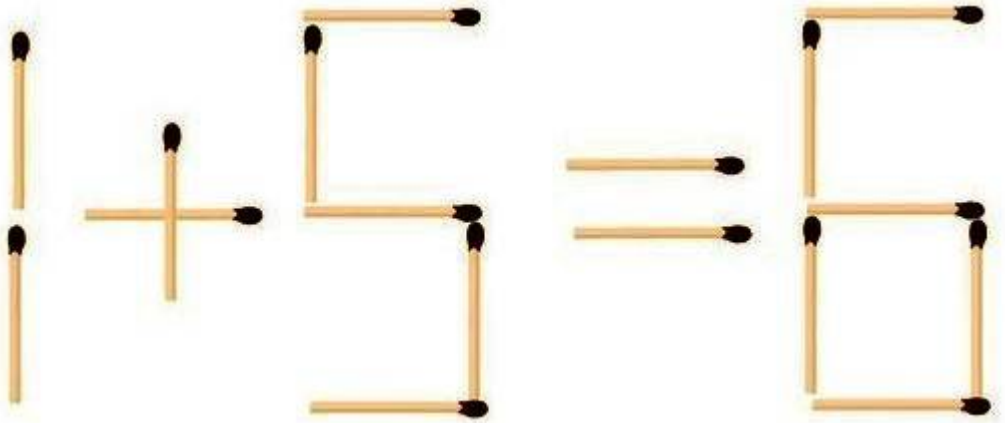

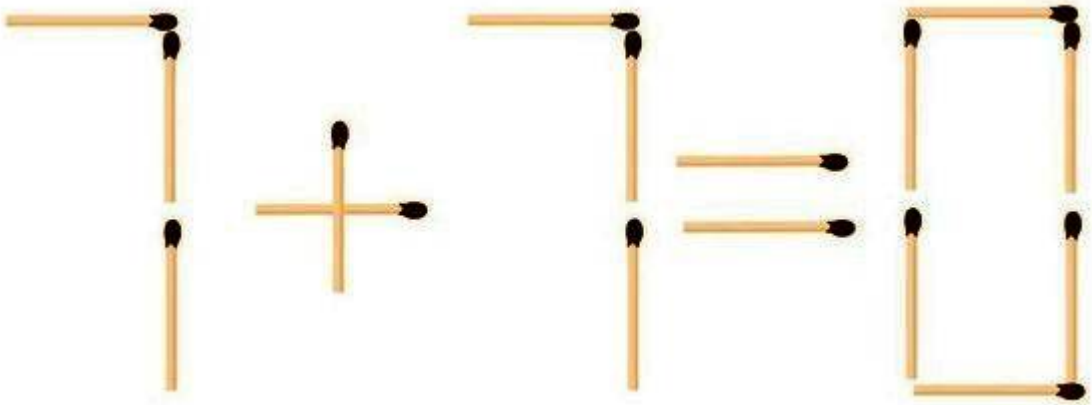

5.

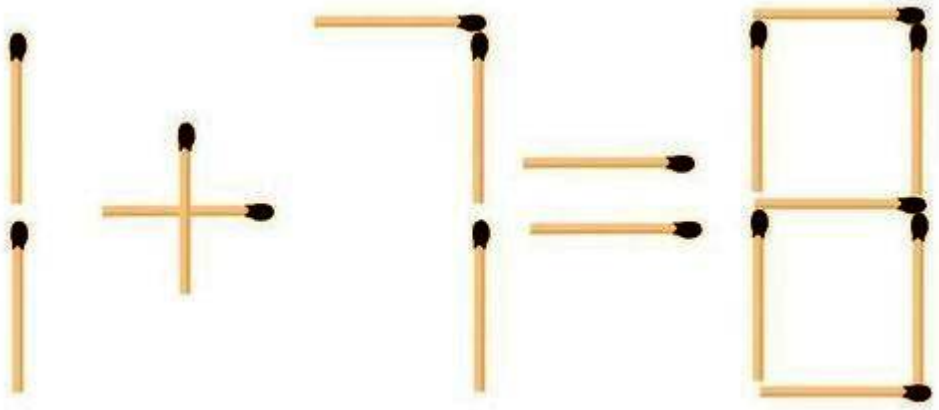
1+7=8